Name: _____ **Grade 2**

Maths

Topic: Numbers: Ten-frame

1. Draw the missing number of bottle tops and write the correct numeral.

a)

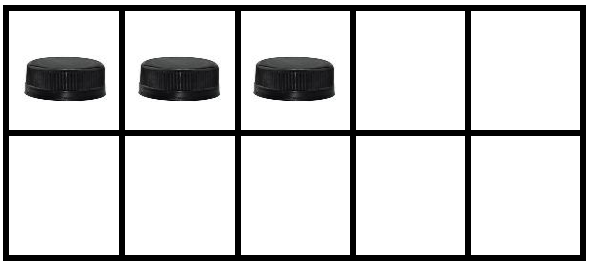

3 and ____ make 10

b)

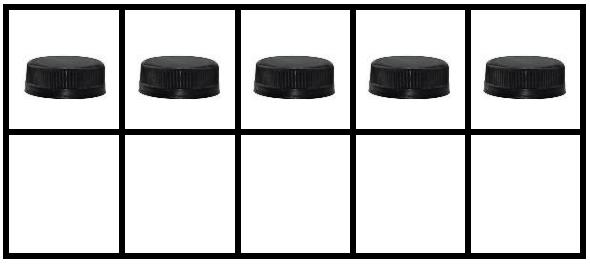

5 and ____ make 10

c)

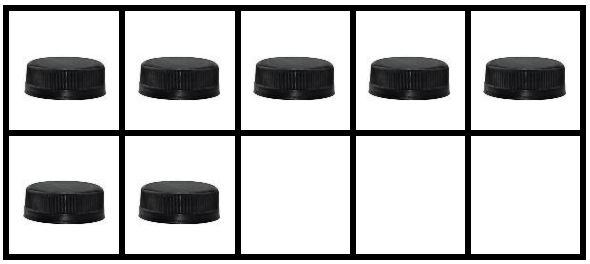

7 and ____ make 10

d)

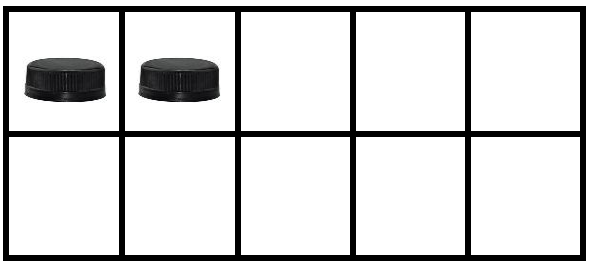

2 and _____ make 10

e)

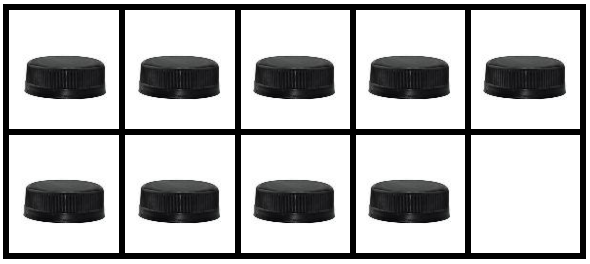

9 and _____ make 10

f)

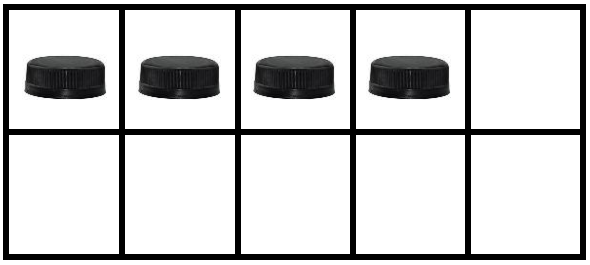

4 and _____ make 10

g)

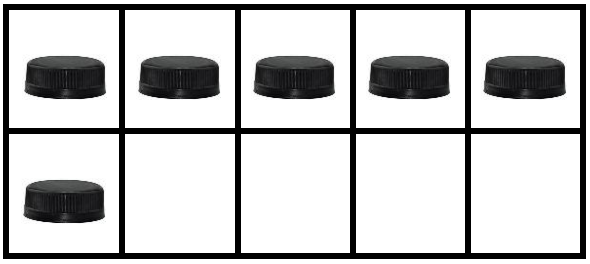

6 and _____ make 10

h)

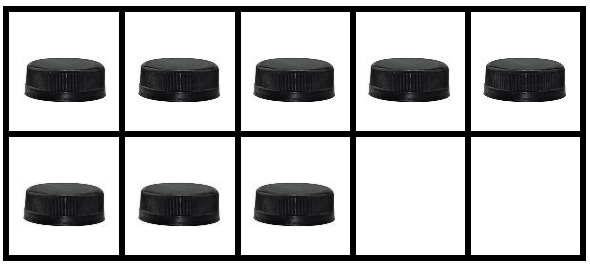

8 and _____ make 10

i)

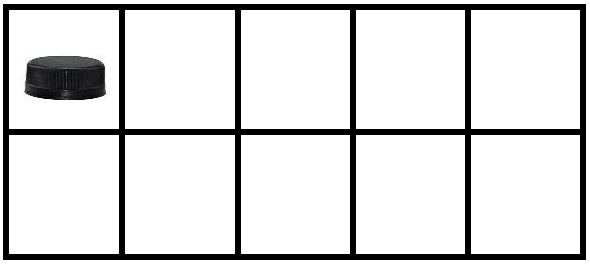

1 and _____ make 10

2. I count and I match.

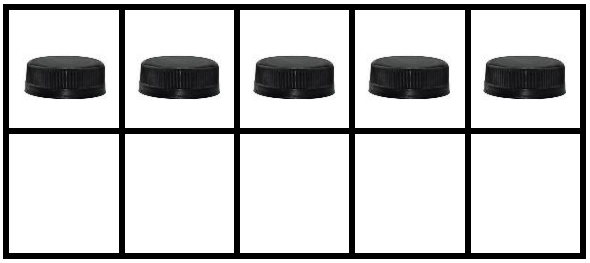

10

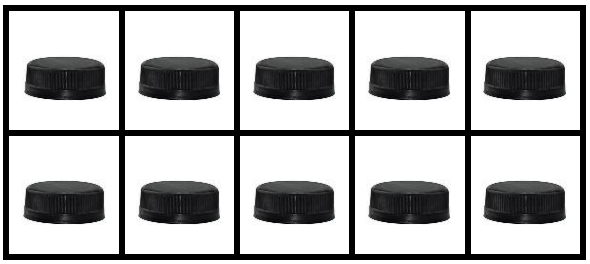

5